Name: _____

Measuring Centimeters

Measure each object with the ruler shown. Round to the nearest centimeter.

a.

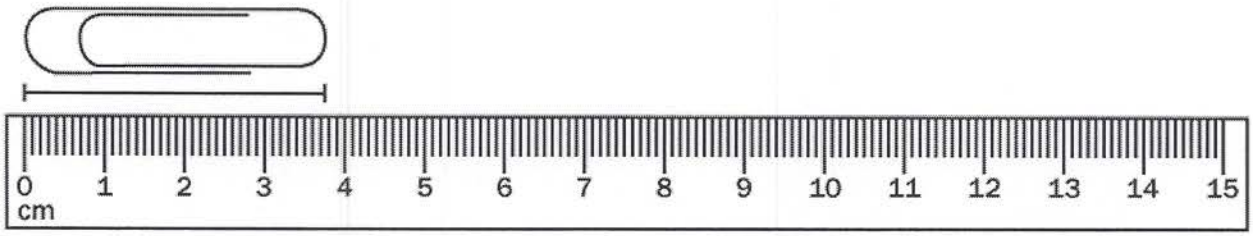

_____

b.

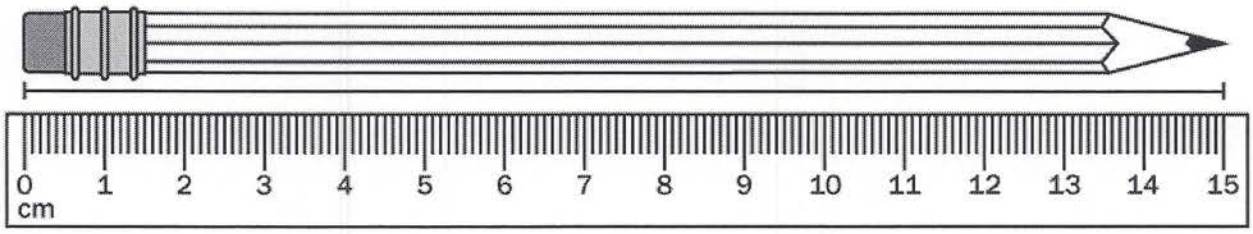

_____

c.

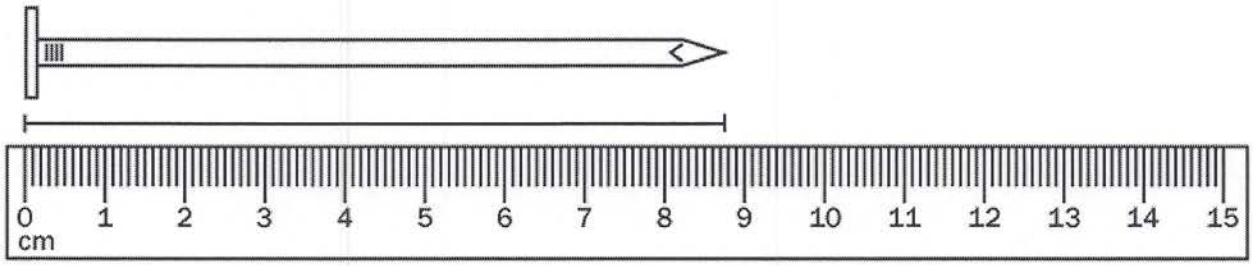

_____

d.

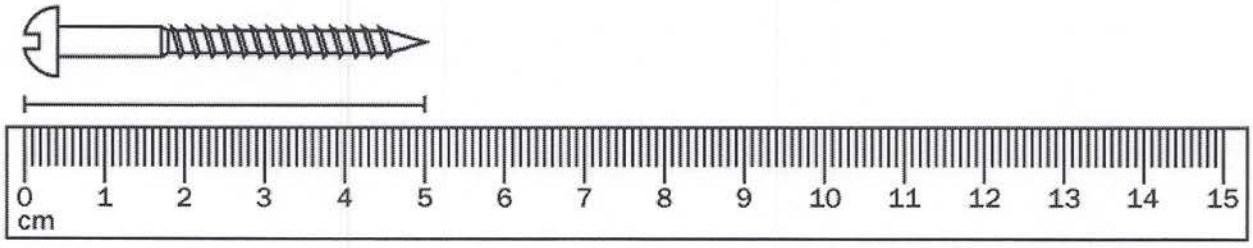

_____

ANSWER KEY

Measuring Centimeters

Measure each object with the ruler shown. Round to the nearest centimeter.

a.

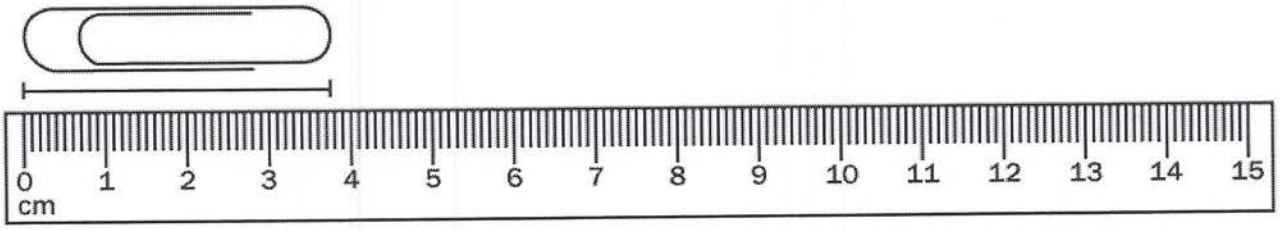

4 cm

b.

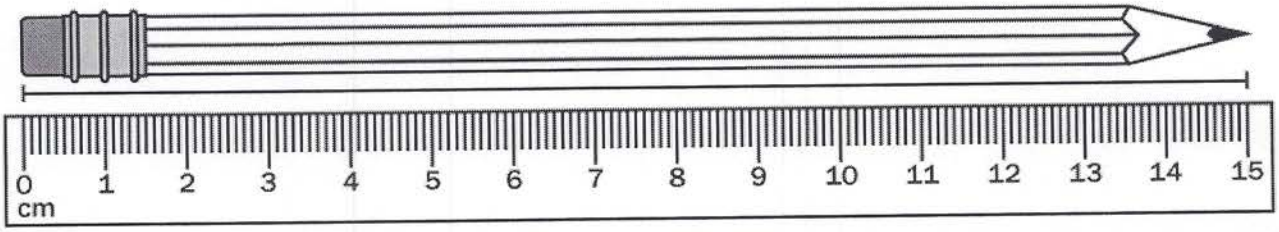

15 cm

c.

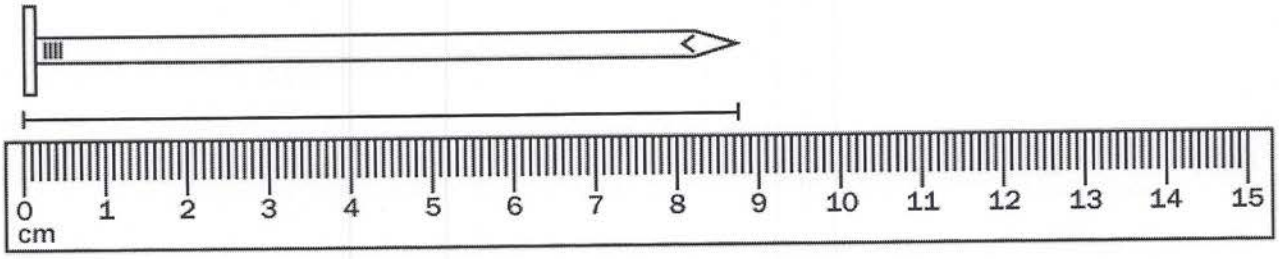

9 cm

d.

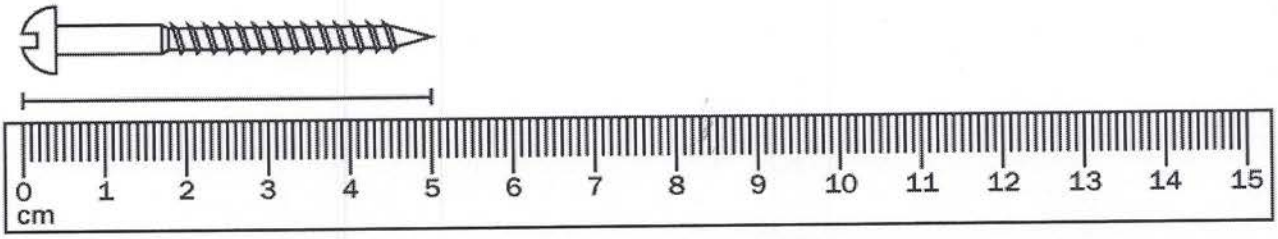

5 cm