Name: _____ Date: _____

COMPARING

Directions: *Circle the greater number.*

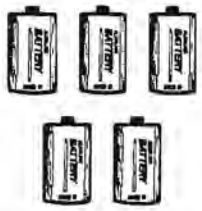

5 3

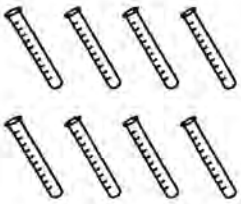

8 6

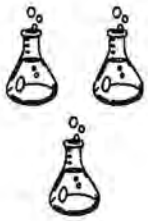

3 4

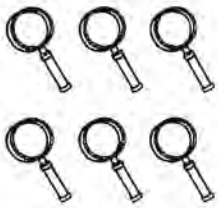

6 7

Directions: *Circle the smaller number.*

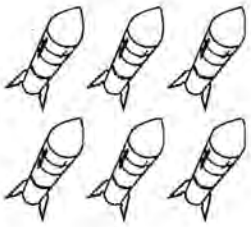

6 5

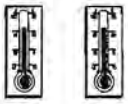

2 4

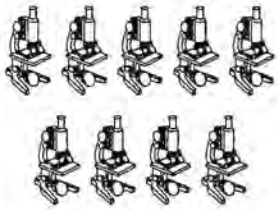

9 7

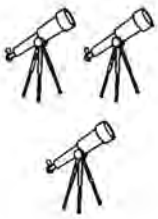

3 8

Name: _____ Date: _____

COMPARING

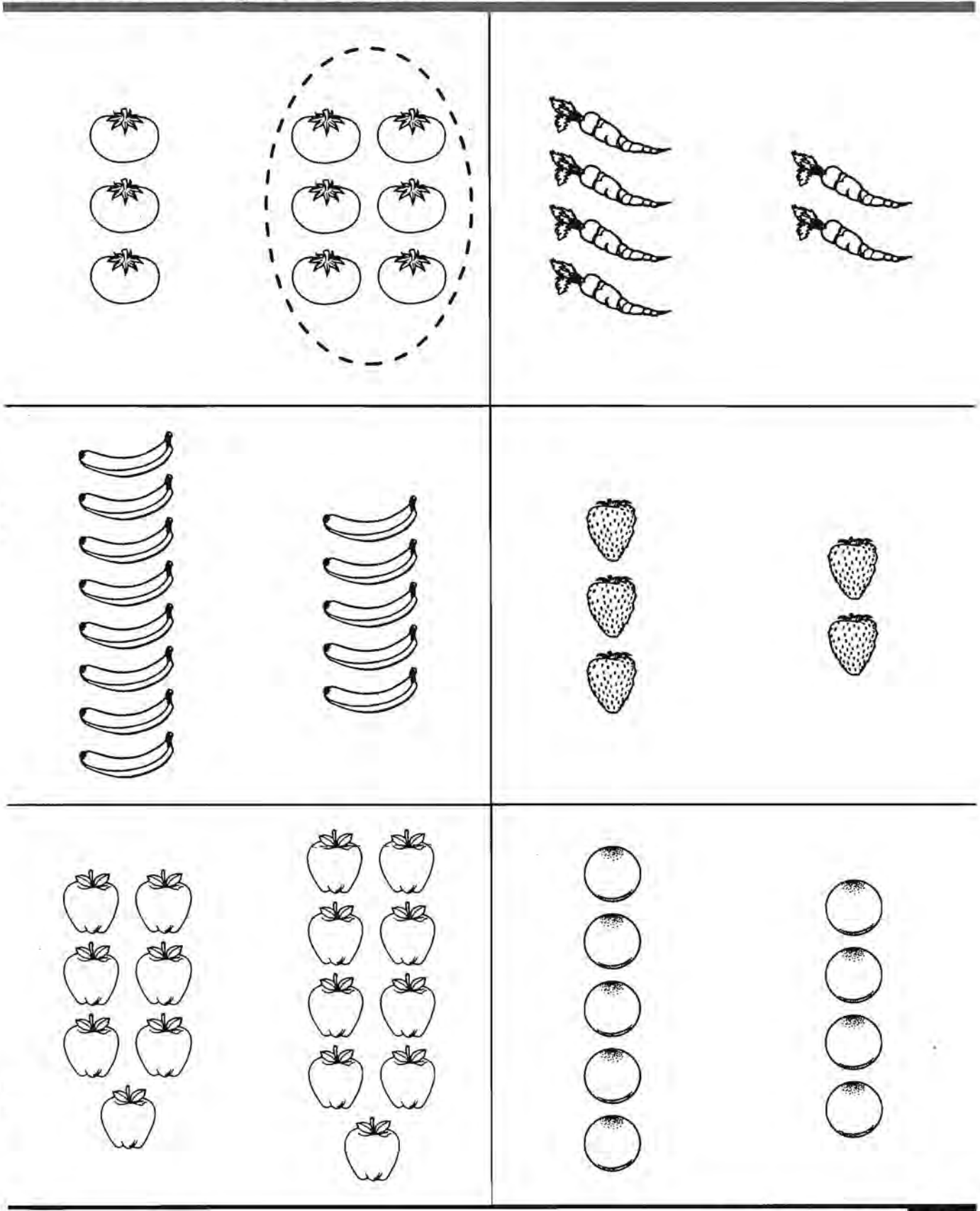

Directions: *Circle the group that has more.*

Name: _____ Date: _____

COMPARING

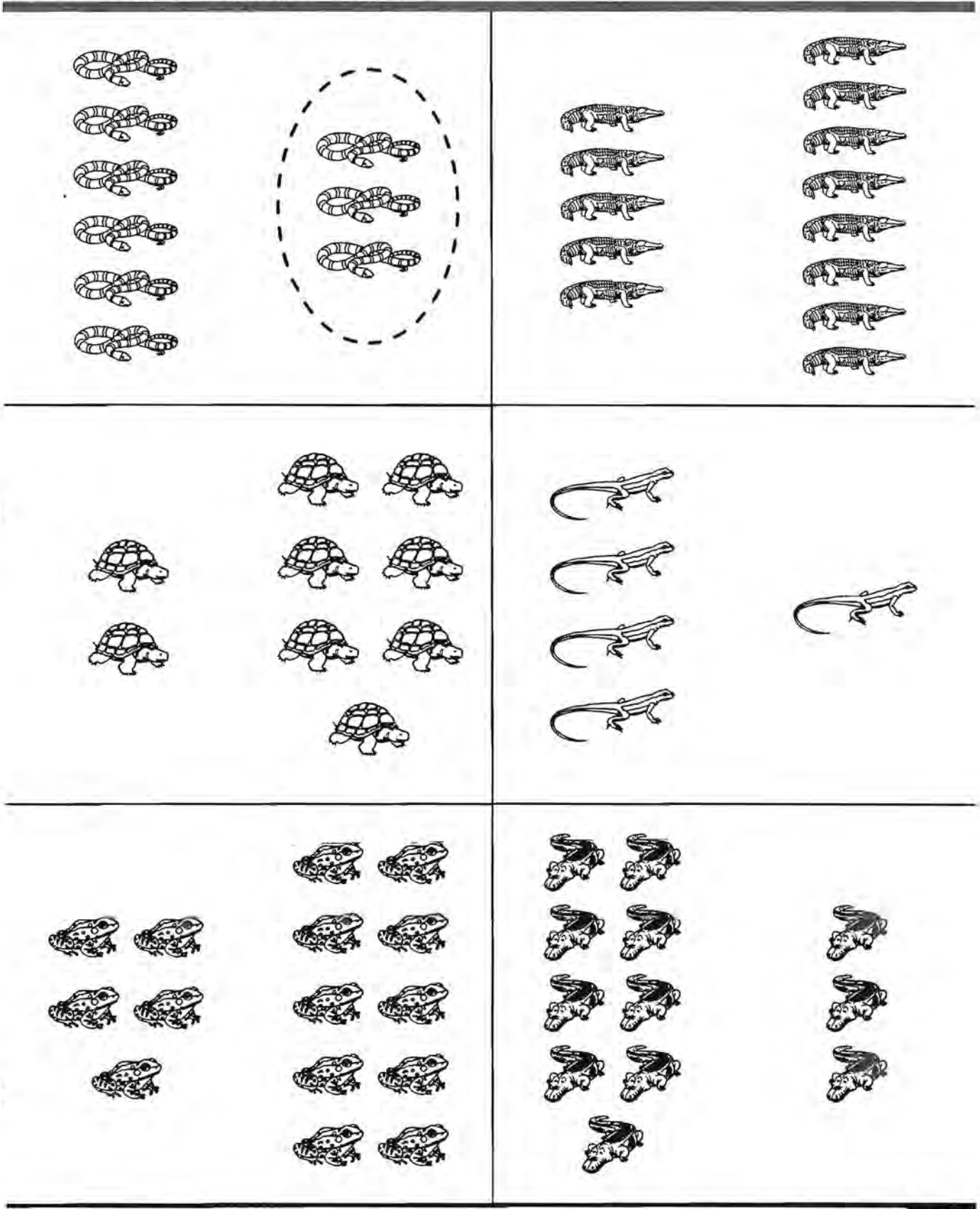

Directions: *Circle the group that has less.*